➜ Textbook 2B p80

Measuring in centimetres

1 Complete the sentences.

These rulers are not real rulers, so the centimetres are not quite the correct length.

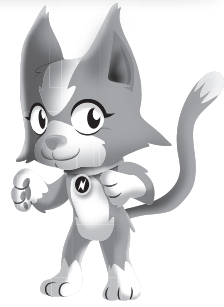

a)

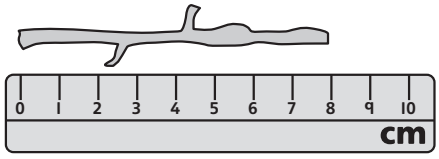

The 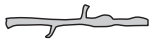 is ☐ cm long.

b)

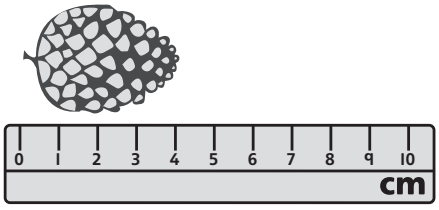

The 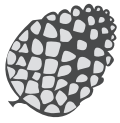 is ☐ cm long.

c) Draw something shorter than 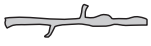 but longer than the 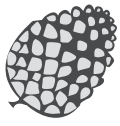 .

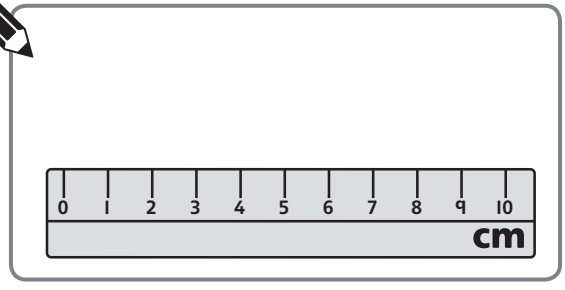

2 Complete the sentences.

a)

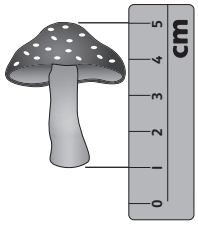

The 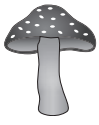 is ☐ cm tall.

b)

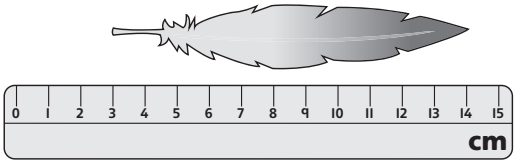

The 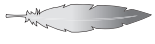 is ☐ cm long.

c) ☐ cm is greater than ☐ cm.

© Pearson Education Ltd 2018